Negative Plays

NAME: _____ BLOCK: _____

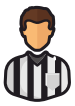

CONVERT EACH SITUATION INTO AN EXPRESSION AND SOLVE. DRAW OUT EXPRESSION ON NUMBER LINE.

10 YARD LOSS (PENALTY) + 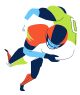 SACKED 5 YARDS

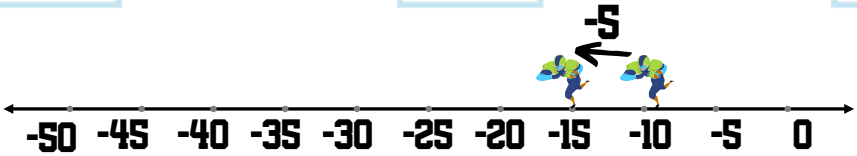

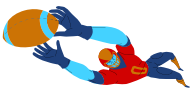

-10 + -5 = -15

2 YARD FUMBLE LOSS + 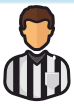 12 YARD LOSS (PENALTY)

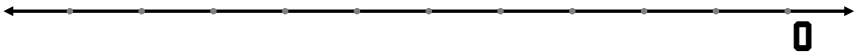

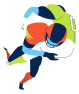

___ + ___ = ___

17 YARD TACKLE FOR LOSS (TFL) + 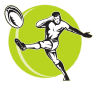 12 YARD HIGH SNAP LOST

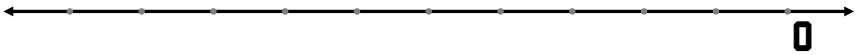

___ + ___ = ___