Name:
Block:

Ascending Order

Write the values in order from least to greatest.

Vertical Jump

1.5 $\frac{20}{0}$ $\frac{4}{4}$ $\frac{5}{4}$ 1.05

Golf Score

-18 5 -5 -9 0

Yards Gained

5.5 $\frac{-8}{4}$ $\frac{12}{6}$ $\frac{-3}{1}$ -10.5

Gameday Temperature

12.05 12.50 $\frac{-12}{6}$ $\frac{-2}{4}$ 11.25

Name:
Block:

KEY

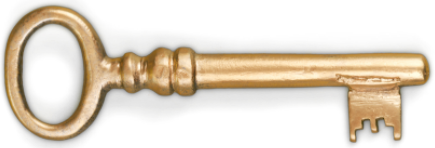

SBL

Ascending Order

Write the values in order from least to greatest.

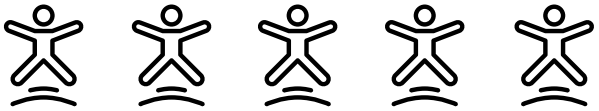

1.5 $\frac{20}{0}$ $\frac{4}{4}$ $\frac{5}{4}$ 1.05

Vertical Jump

$\frac{20}{0}$	$\frac{4}{4}$	1.05	$\frac{5}{4}$	1.5

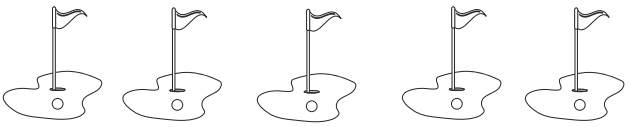

-18 5 -5 -9 0

Golf Score

-18	-9	-5	0	5

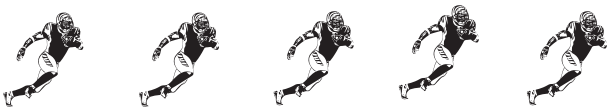

5.5 $\frac{-8}{4}$ $\frac{12}{6}$ $\frac{-3}{1}$ -10.5

Yards Gained

-10.5	$\frac{-8}{4}$	$\frac{-3}{1}$	$\frac{12}{6}$	5.5

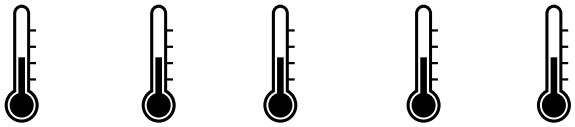

12.05 12.50 $\frac{-12}{6}$ $\frac{-2}{4}$ 11.25

Gameday Temperature

$\frac{-2}{4}$	$\frac{-12}{6}$	11.25	12.50	12.05